ST.THOMAS KINDERGARTEN, SAHIBABAD MATHS PRACTICE SHEET CYCLE-I

TOTAL MARKS:- 25 WRITTEN:- 20


ORAL:- 5

NAME:-____

ROLL NO. :- ____ DATE:-___

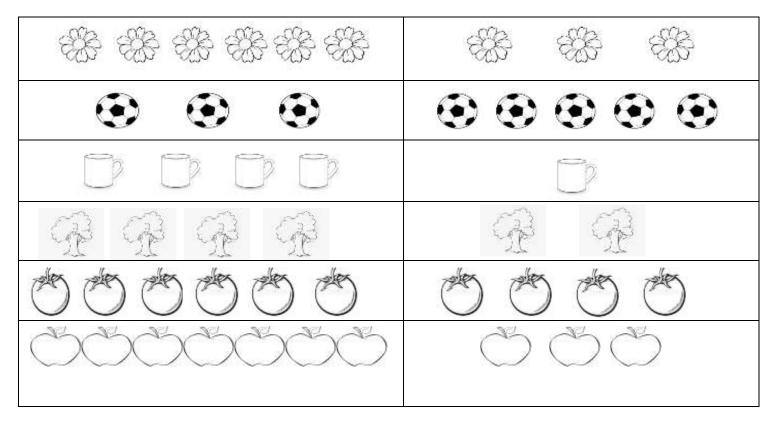
Q1. Circle the big pictures from the following pictures:-


(1x6=6)



Q2. Colour the group of pictures which are more in numbers:-

(1x6=6)





Oral:- Learn the name of the different shapes.(Ex.-Rectangle, triangle, square, circle)