ST.THOMAS KINDERGARTEN, SAHIBABAD

MATHS PRACTICE WORKSHEET

CYCLE-II

NAME:- _____ CLASS :- NURSERY

Q1. Write counting 11 to 15: -

T	O

Q2.

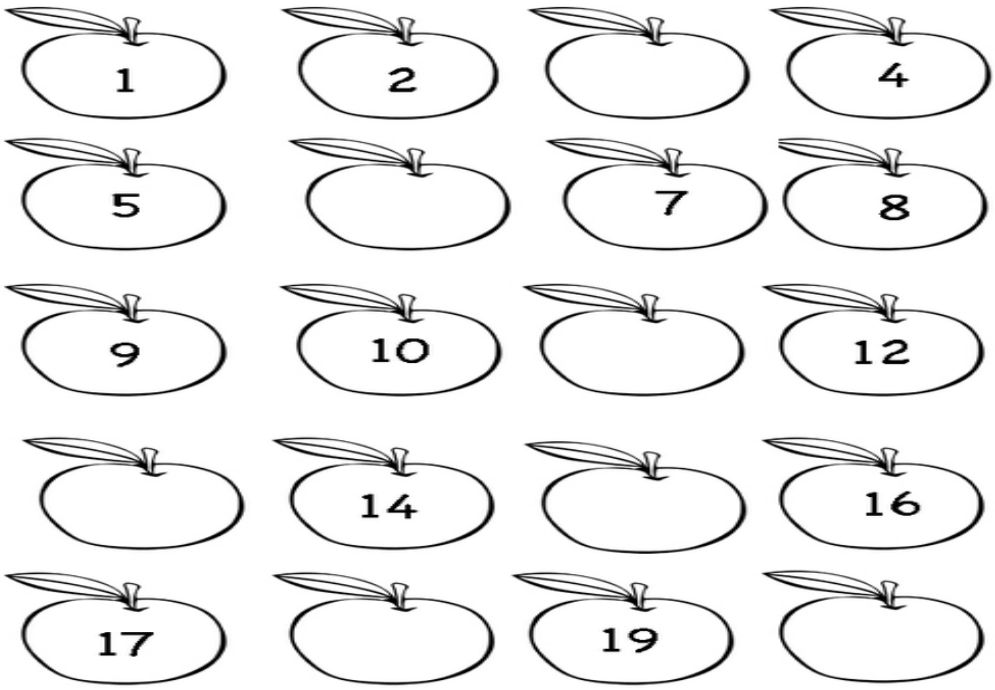

write the missing numbers:-

Q3.

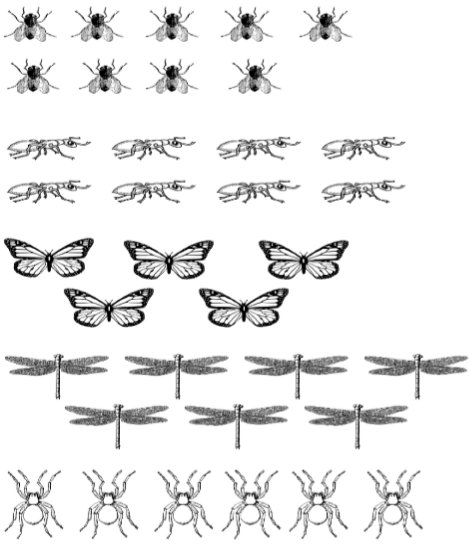

Match the following pictures with the given numbers: -

5

9

8

6

7

Q4. Count the objects and circle the correct number:-

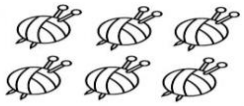 3 6 9	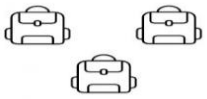 4 5 3
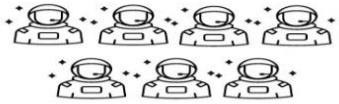 7 4 8	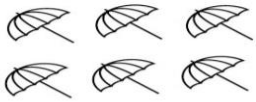 3 6 9
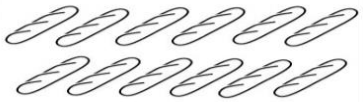 2 12 5	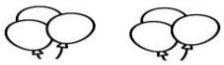 1 6 2

Q5.

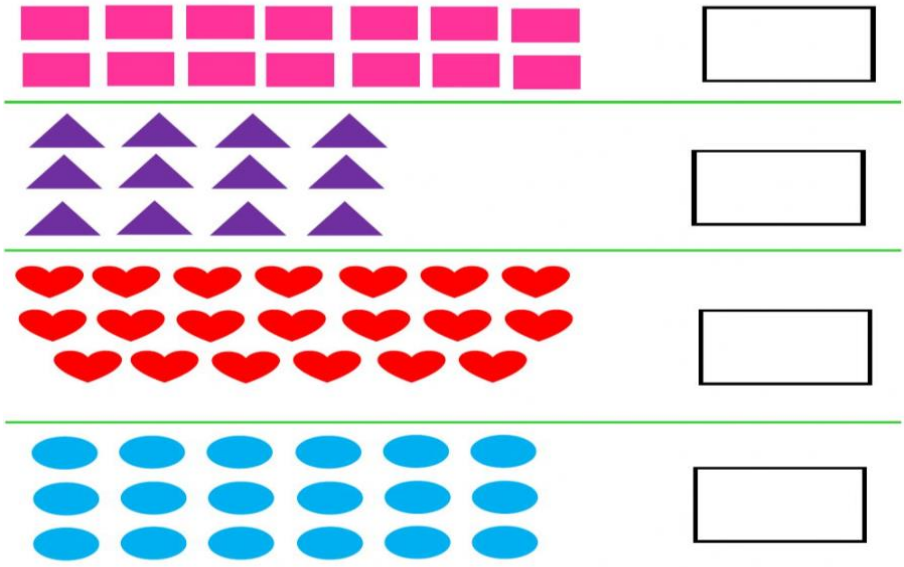

Count and write: -