ST. THOMAS KINDERGARTEN, SAHIBABAD

MATHEMATICS PRACTICE SHEET

CYCLE-I (2024-2025)

NAME:- _____ CLASS – NURSERY DATE:-_____

1. Identify the number '2' & circle it.

5	2	3	1	2	3
4	6	9	7	1	1
1	8	2	4	2	2
3	2	6	5	1	5

2.

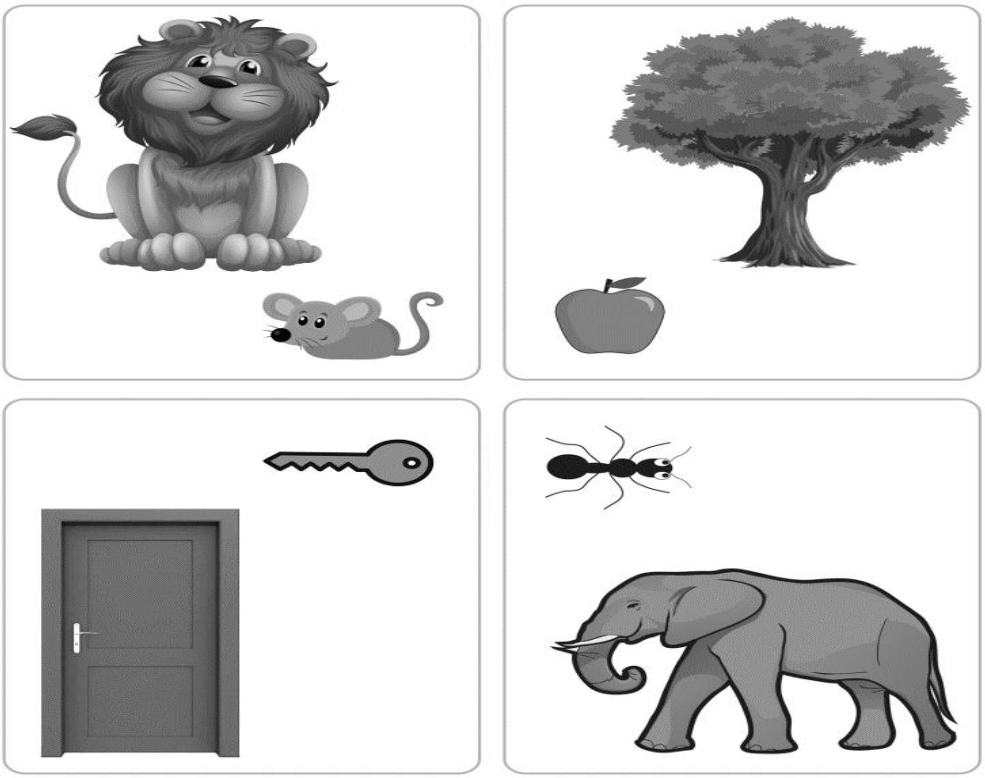

Tick (√) the smaller object in each box:-

3.

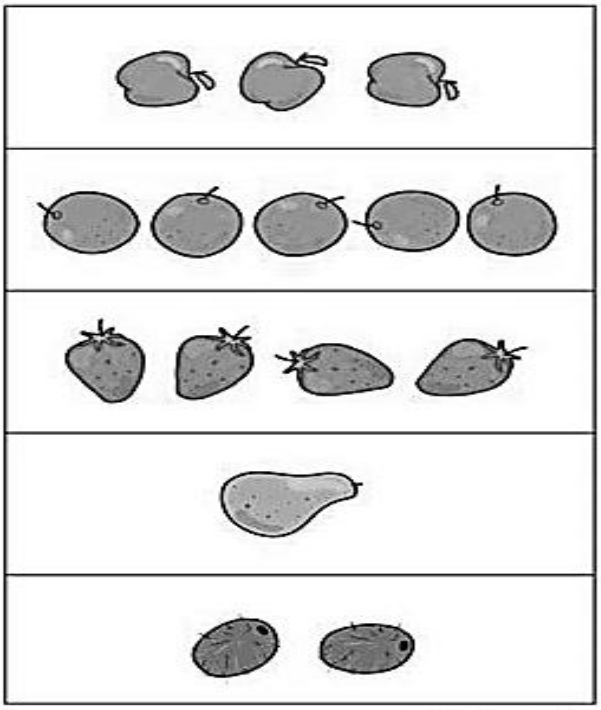

Count & match with the correct number:-

3

1

5

2

4

4.

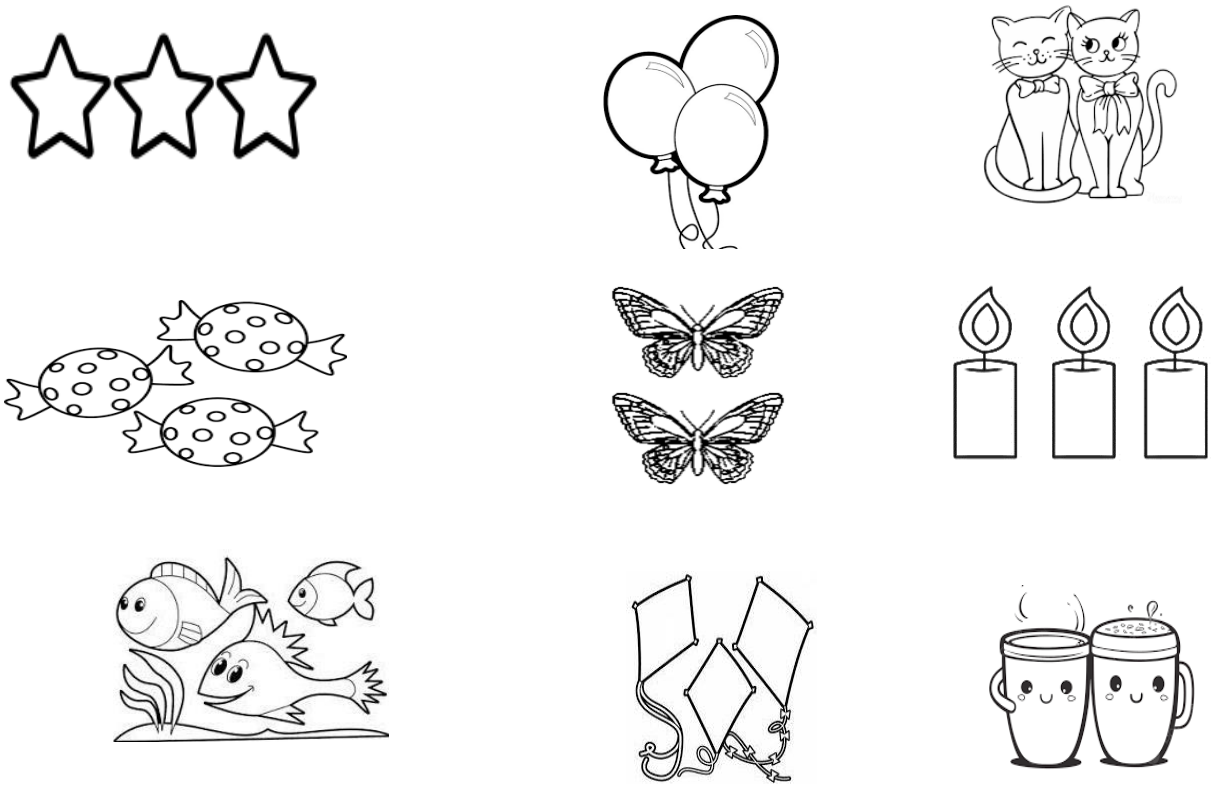

Identify and circle the groups with 3 number of objects :-

5.

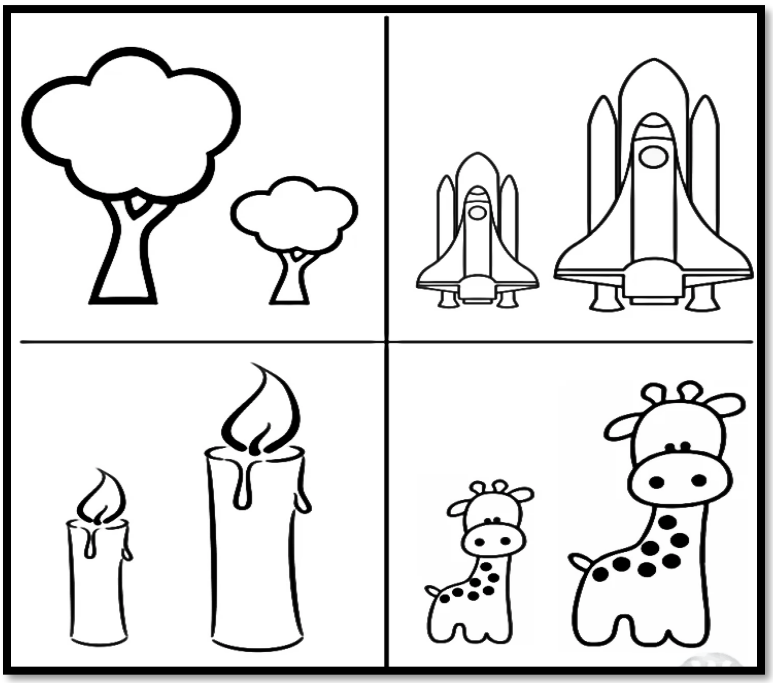

Circle the taller objects in each box: -

6.

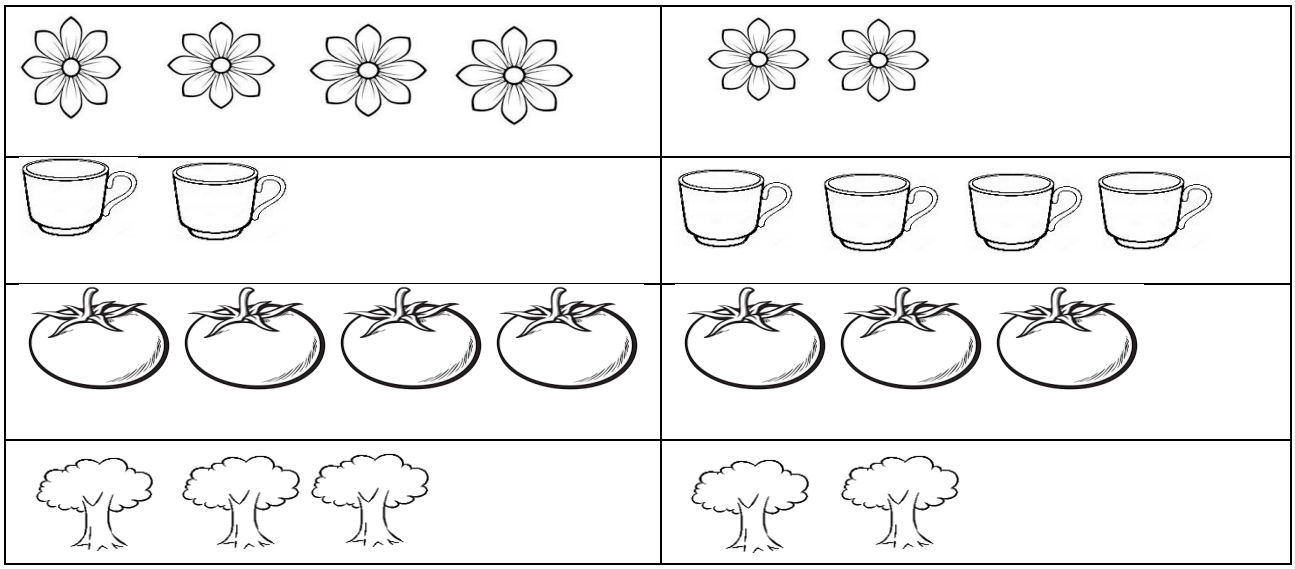

Colour the group of pictures which are more in numbers.