ST.THOMAS KINDERGARTEN, SAHIBABAD

MATHS PRACTICE WORKSHEET

CYCLE-IV (2023-24)

NAME:- _____ CLASS- NURSERY

Q1. Write counting 41 to 50: -

T	O

Q2. Count and write:

1.

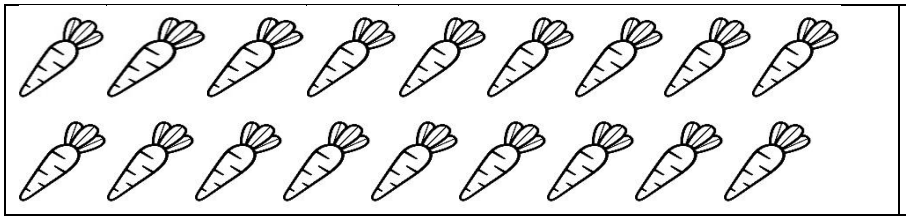

_____

2.

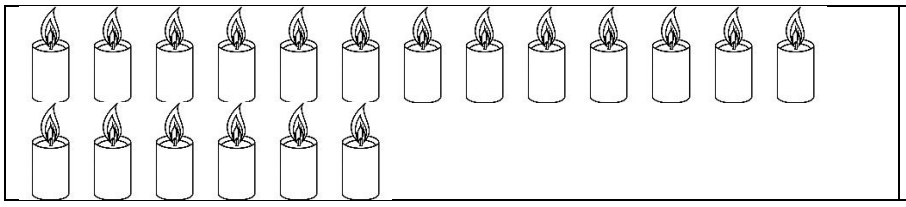

_____

Q3.

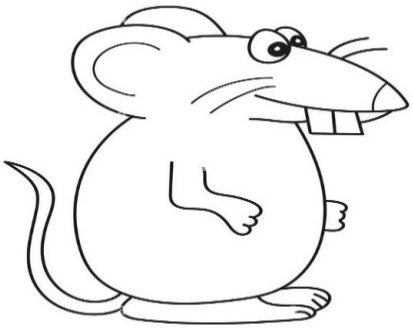

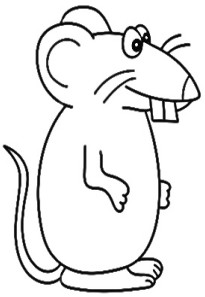

Colour the fat mouse with grey and thin mouse with brown:-

Q4.

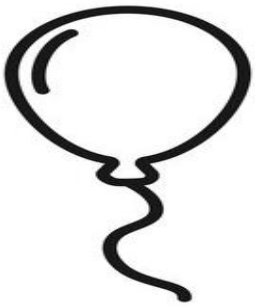

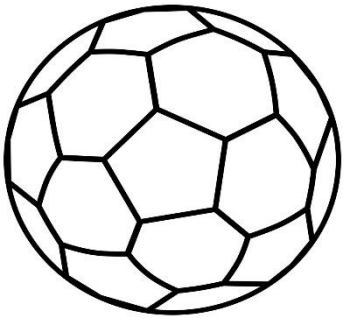

Circle the heavy object and cross the light object :-

Q5. Write the numbers that comes before the given number:-

	33
	19
	10

	23
	28
	45