ST. THOMAS KINDERGARTEN, SAHIBABAD
MATHEMATICS PRACTICE SHEET
CYCLE-I (2024-2025)

NAME:- _____ CLASS-PREP. SEC ___ DATE:- _____

Q1

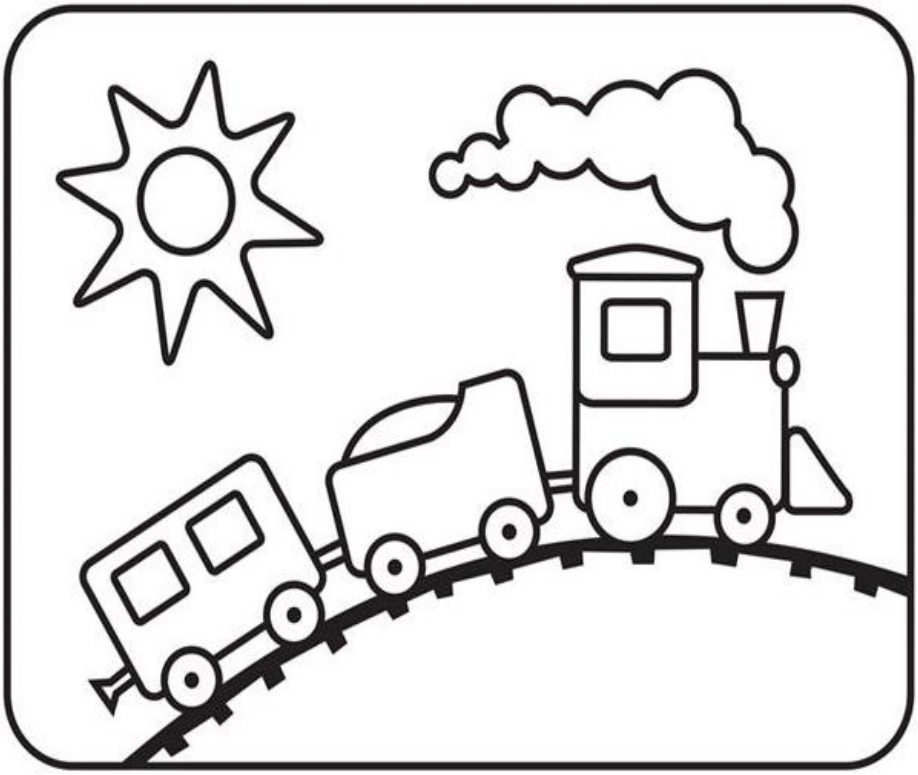

Count and write the total number of circle shapes in the picture given below.

= ___

Q2

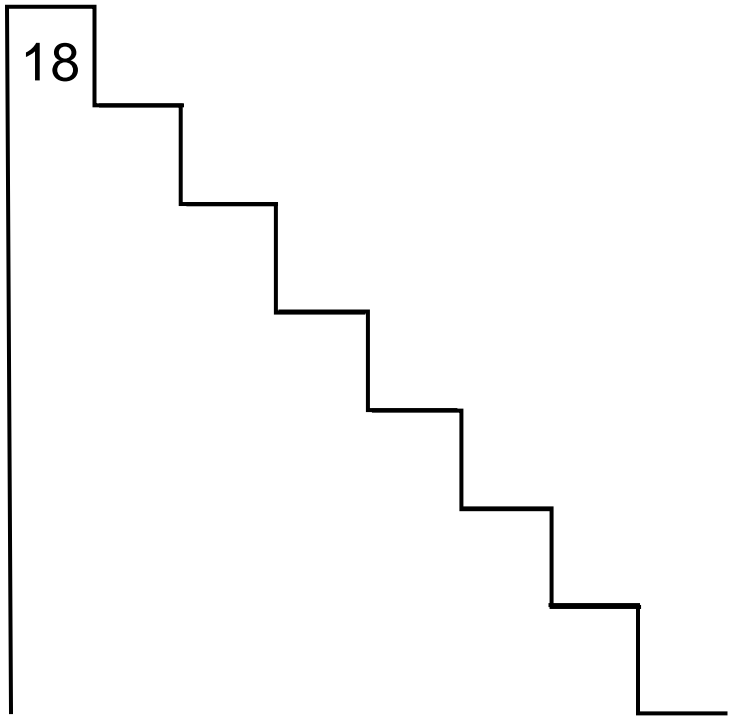

Write the counting in the backward order to reach the bottom.

Q3 See the sequence and fill the box with correct number.

25	26	27	28	

77	78	79	80	

42	43	44	45	

96	97	98	99	

Q4

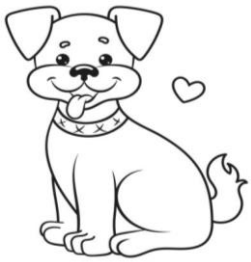

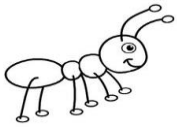

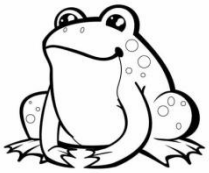

Compare the images and tick (√) the smallest object.

Q5 Write counting 71 to 100.

T	O
7	1
•	•
•	•
•	•
•	•
•	•
•	•
•	•
•	•
•	•
•	•

T	O
8	1
•	•
•	•
•	•
•	•
•	•
•	•
•	•
•	•
•	•
•	•

H	T	O
	9	1
	•	•
	•	•
	•	•
	•	•
	•	•
	•	•
	•	•
	•	•
•	•	•